Number Bonds of 20 Wheel

1.

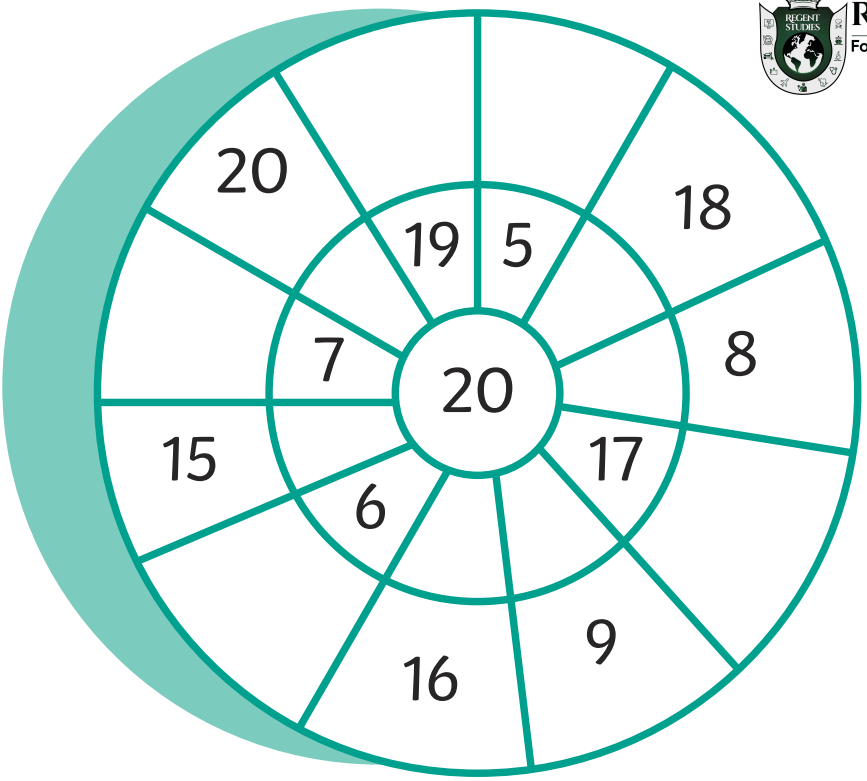

Find the missing numbers to make each part of the wheel total 20.

2.

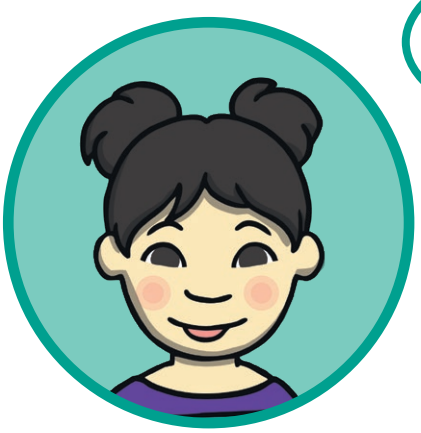

If 7 + 3 = 10, then 17 + 3 = 20.

Do you agree? yes no

Explain your reasoning.

Number Bonds of 20 Wheel

3. 12 + 8 = 20

What other addition or subtraction facts can you find using this known fact?

4. True or false?

11 + 9 = 10 + 2 + 8

Circle the correct answer. true false

Explain why.

Number Bonds of 20 Wheel **Answers**

1.

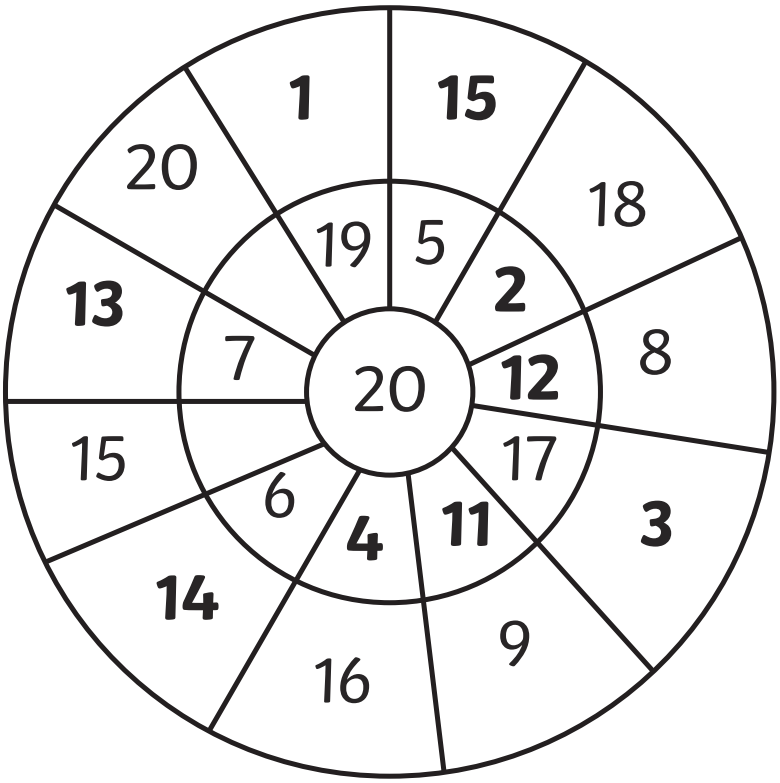

2. Do you agree? yes no

Explain your reasoning.

20 is 10 more than 10. 17 is 10 more than 7 but the 3 is the same. Therefore, both sides of the equal sign have increased by 10 so the number sentence is correct.

Number Bonds of 20 Wheel **Answers**

3. **8 + 12 = 20** **20 – 12 = 8** **12 = 20 – 8**

   20 = 8 + 12 **20 – 8 = 12** **8 = 20 – 12**

   20 = 12 + 8

4. 11 + 9 = 10 + 2 + 8

   Circle the correct answer. true false

   Explain why.

   11 + 9 = 20. 2 + 8 = 10 so 10 + 2 + 8 = 20. Therefore, both sides of the equals sign have a total of 20.